Naming Angles

At Home
At School

Quick Review

An angle is formed when 2 lines meet.

right angle

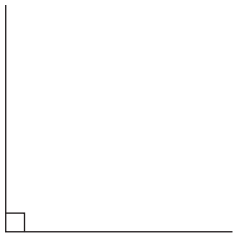

straight angle

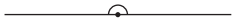

An **acute angle** is less than a right angle.

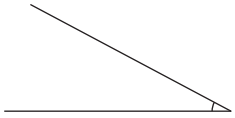

An **obtuse angle** is greater than a right angle, but less than a straight angle.

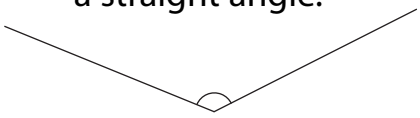

A **reflex angle** is greater than a straight angle.

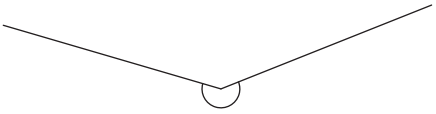

Try These

1. Name each angle as a right, acute, obtuse, straight, or reflex angle.

a)

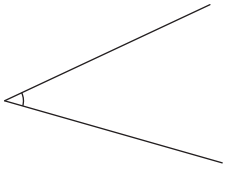

_____

b)

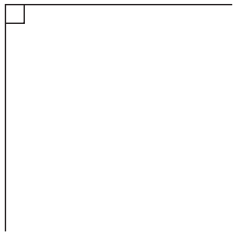

_____

c)

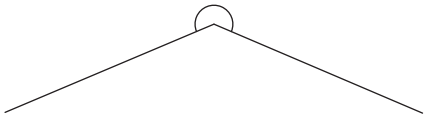

_____

d)

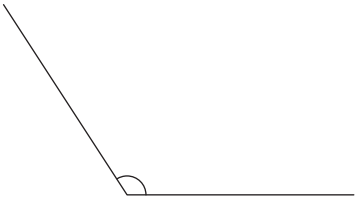

_____

Practice

1.

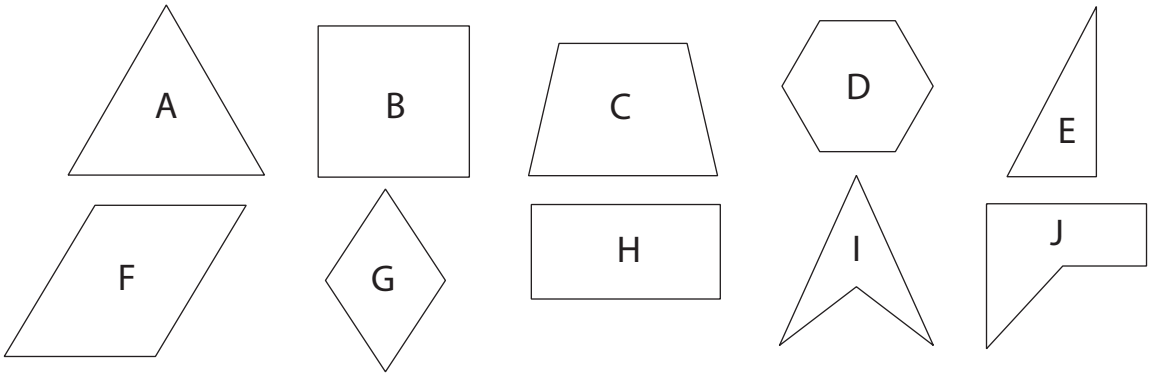

List the shapes with:

a) a right angle _____ **b)** an obtuse angle _____

c) an acute angle _____ **d)** a reflex angle _____

2. Name each angle.

a)

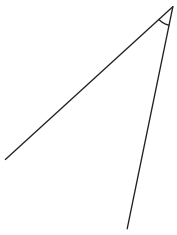

_____

b)

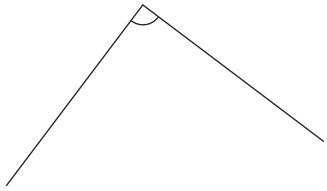

_____

c)

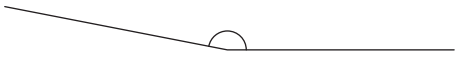

_____

d)

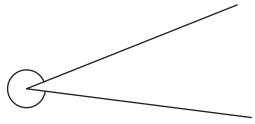

_____

Stretch Your Thinking

Think about the angles formed by the hour hand and the minute hand on a clock. Write a time when the angle is:

a) an acute angle _____ **b)** an obtuse angle _____

c) a right angle _____ **d)** a reflex angle _____